Year 1 Assessment Paper

Maths worksheets from urbrainy.com

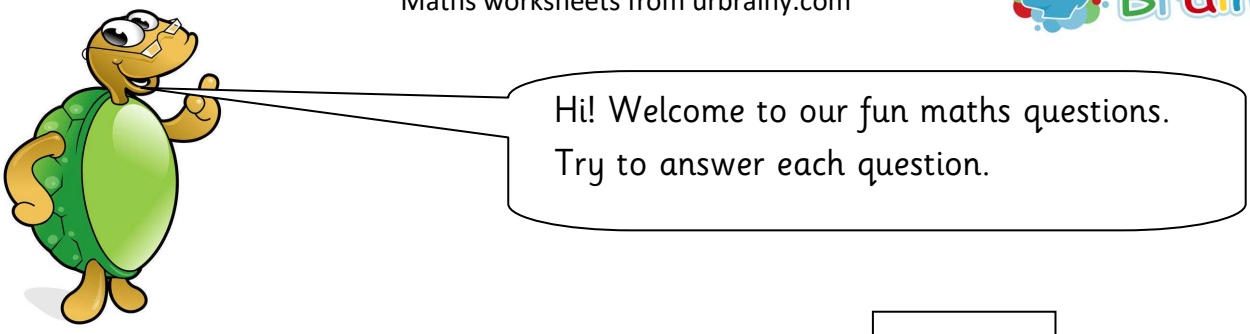

1. What is one more than16?

2. What is one more than14?

3. What is one more than 49?

4. What is one more than 69?

5.

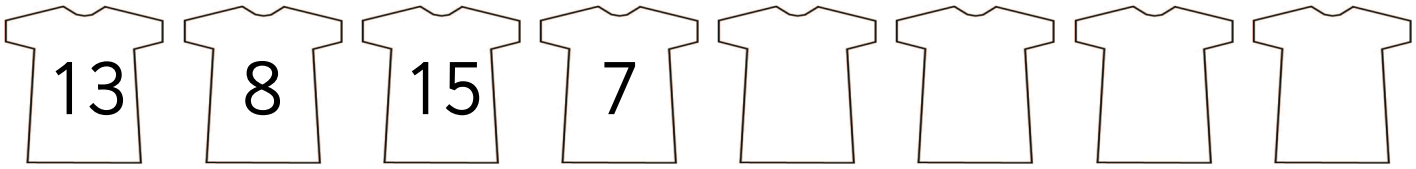

Write the numbers in order of size starting with the smallest.

6.

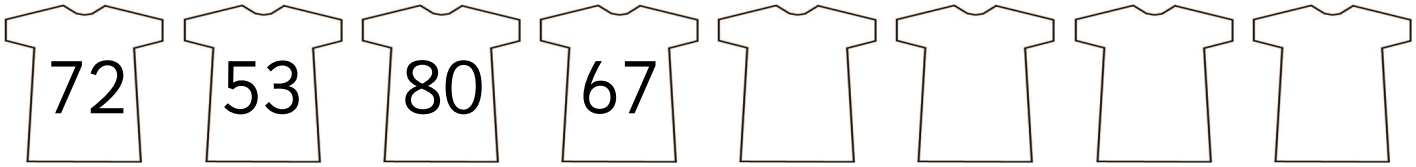

Write the numbers in order of size starting with the smallest.

Name:

7. 23 is one less than → ☐

8. 77 is one less than → ☐

9.

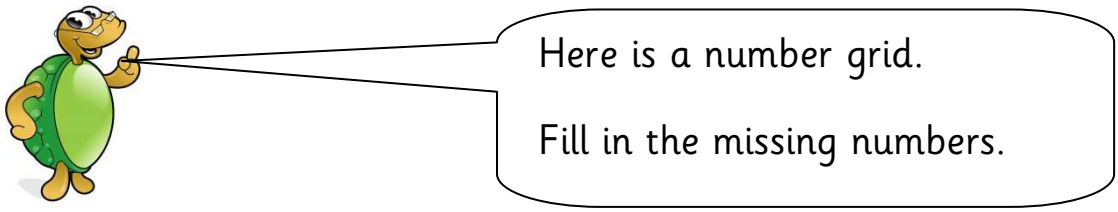

59 is one less than → ☐

10.

1	2	3		5	6	7		9	
11			14			17		19	20

11. Fill the numbers in on this grid:

31	32	33		35		37	38	39	40
41	42		44	45	46		48		50
51		53	54		56	57	58	59	

Name:

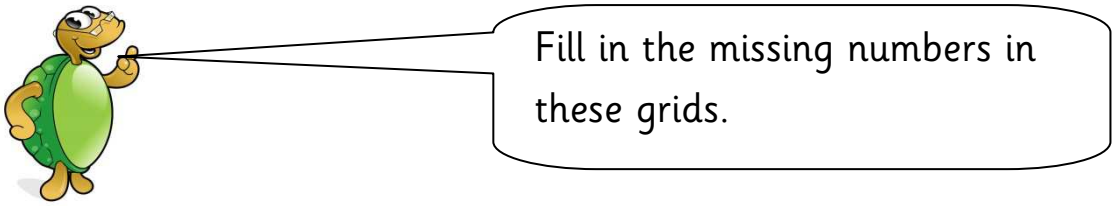

12.

2	4					14

13.

5		15				35

14.

10			40			70

Complete:

15. 4 + ☐ = 10

16. 10 – ☐ = 6

17. 14 + ☐ = 20

18. 20 – ☐ = 14

19.

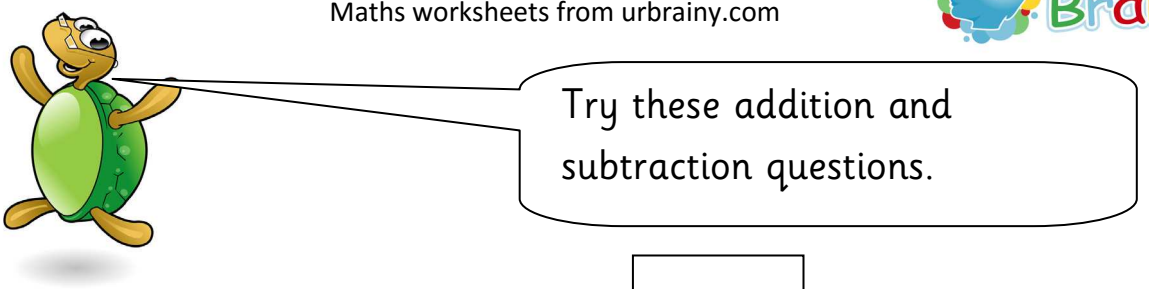

Write a pair of numbers in the boxes that add up to 13.

☐ + ☐ = 13

20. 3 + 5 = ☐

21. 12 + 6 = ☐

22. 4 + 16 = ☐

23. 13 + ☐ = 19

24. 9 – 5 = ☐

25. 16 – 3 = ☐

26. 12 – ☐ = 5

27. Dan has 6 pens. Sara has 4 pens.
How many pens do they have altogether? ☐

28. Sam has 5 more pencils than Harry.
Harry has 9 pencils.
How many pencils does Sam have? ☐

Name:

29.

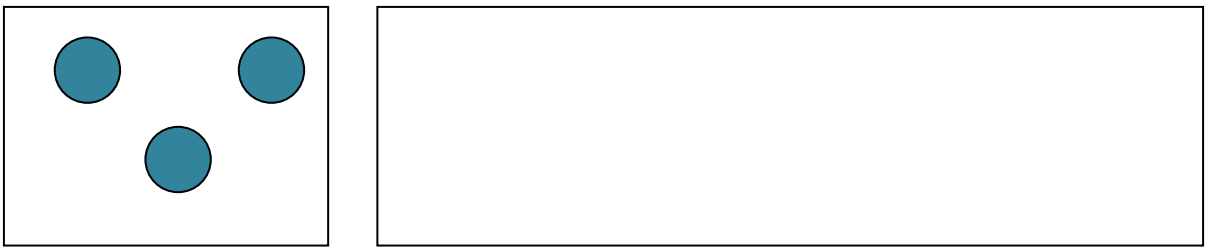

Draw double the number of balls.

30. What is double 5?

31.

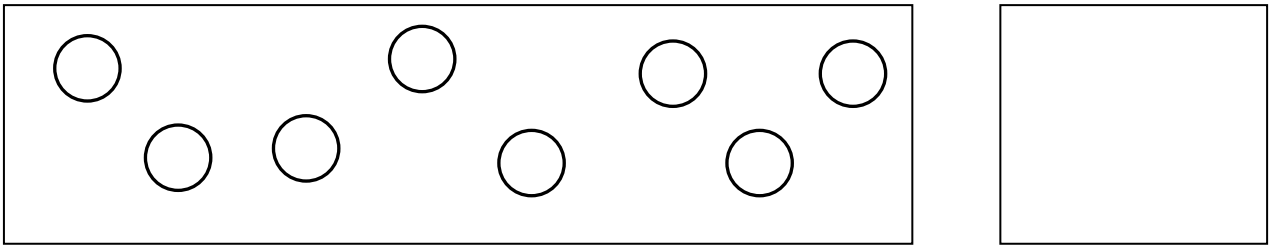

Colour half of the number of balls. How many did you colour?

32. What is half of 14?

33. Sam buys 3 bags of sweets.
Each bag has 4 sweets in.
How many sweets has he altogether?

34.

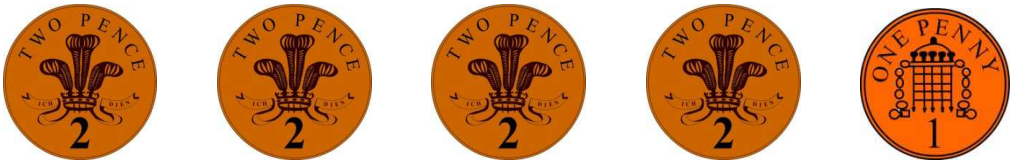

How much money is there?

p

35.

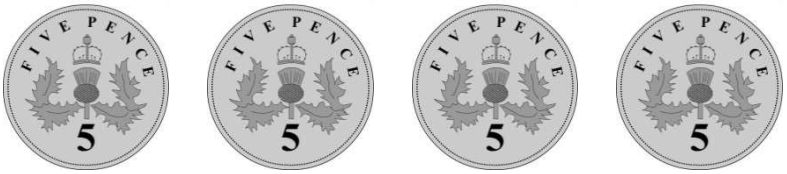

How much money is there?

p

36.

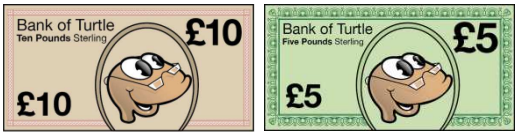

How much money is there?

£

37. Jack buys 5 sweets.
Each sweet costs 2p.
How much did Jack spend?

p

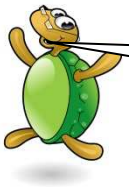

Colour half of each shape.

38.

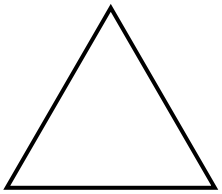

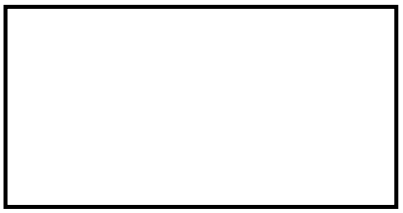

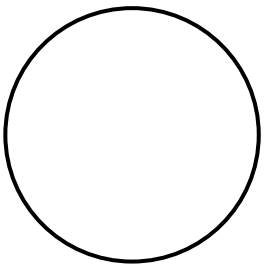

Now colour a quarter of this shape.

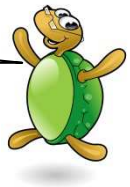

39.

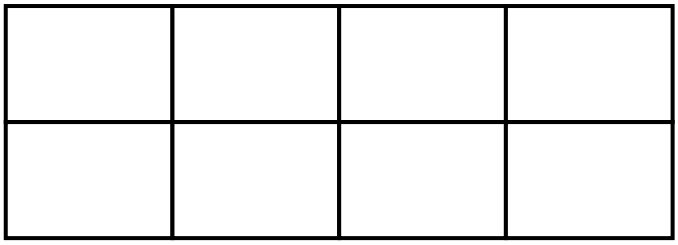

40. Which line is longer?

a. _____

b. _____

41.

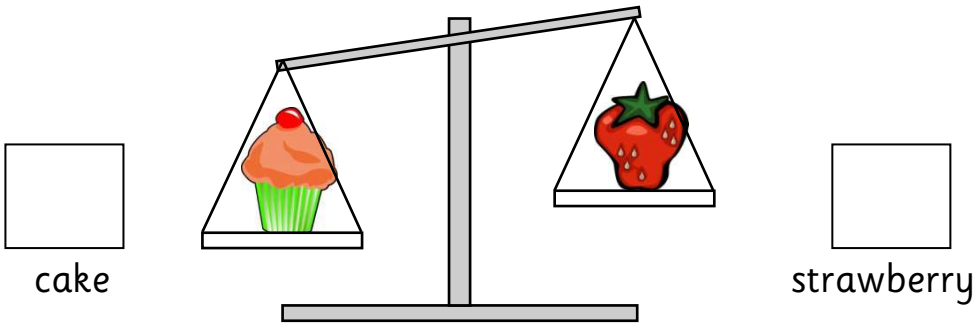

Tick which is heavier: the cake or the strawberry?

42.

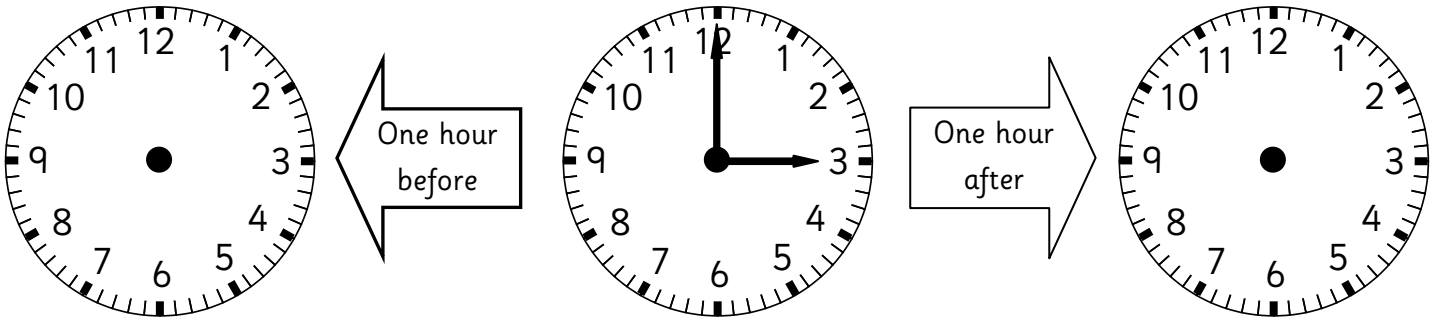

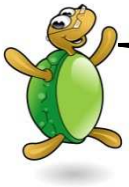

Draw the times one hour before and one hour after these times.

Write down the times shown on these clocks.

43.

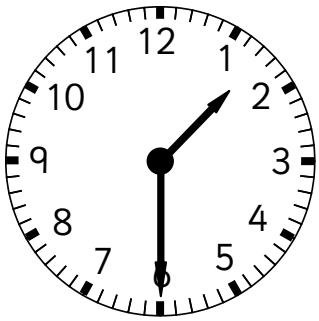

Half past .....

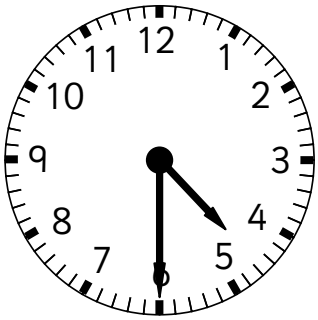

Half past .....

44. Circle the times which are longer than an hour.

1 minute 1 day 1 month 1 second 1 year

45. What day comes after Wednesday? .....

46.

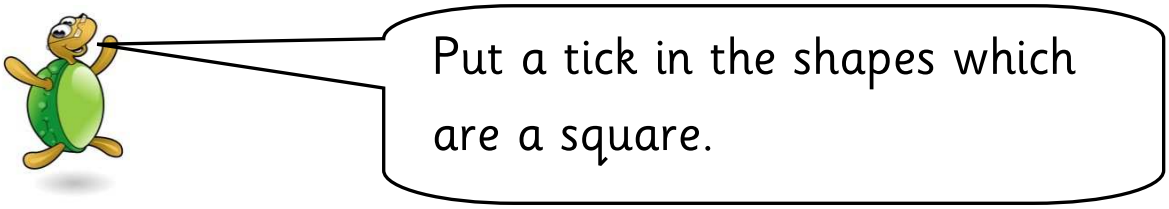

What day comes before Friday? .....

47.

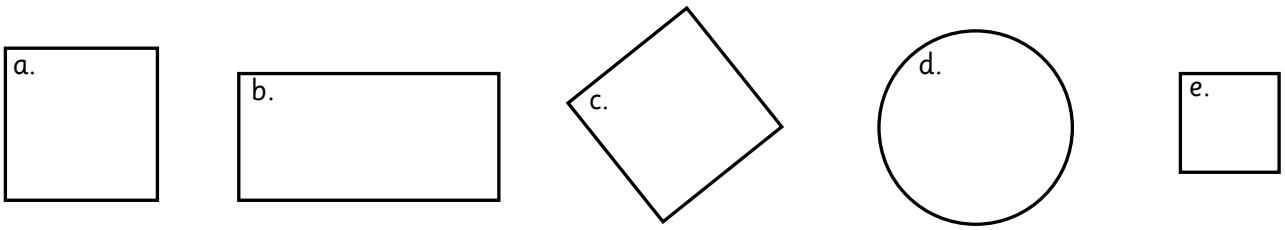

48. Which of these shapes are **cubes**?

Colour cubes green. 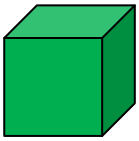 Colour all other shapes red. 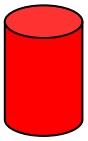

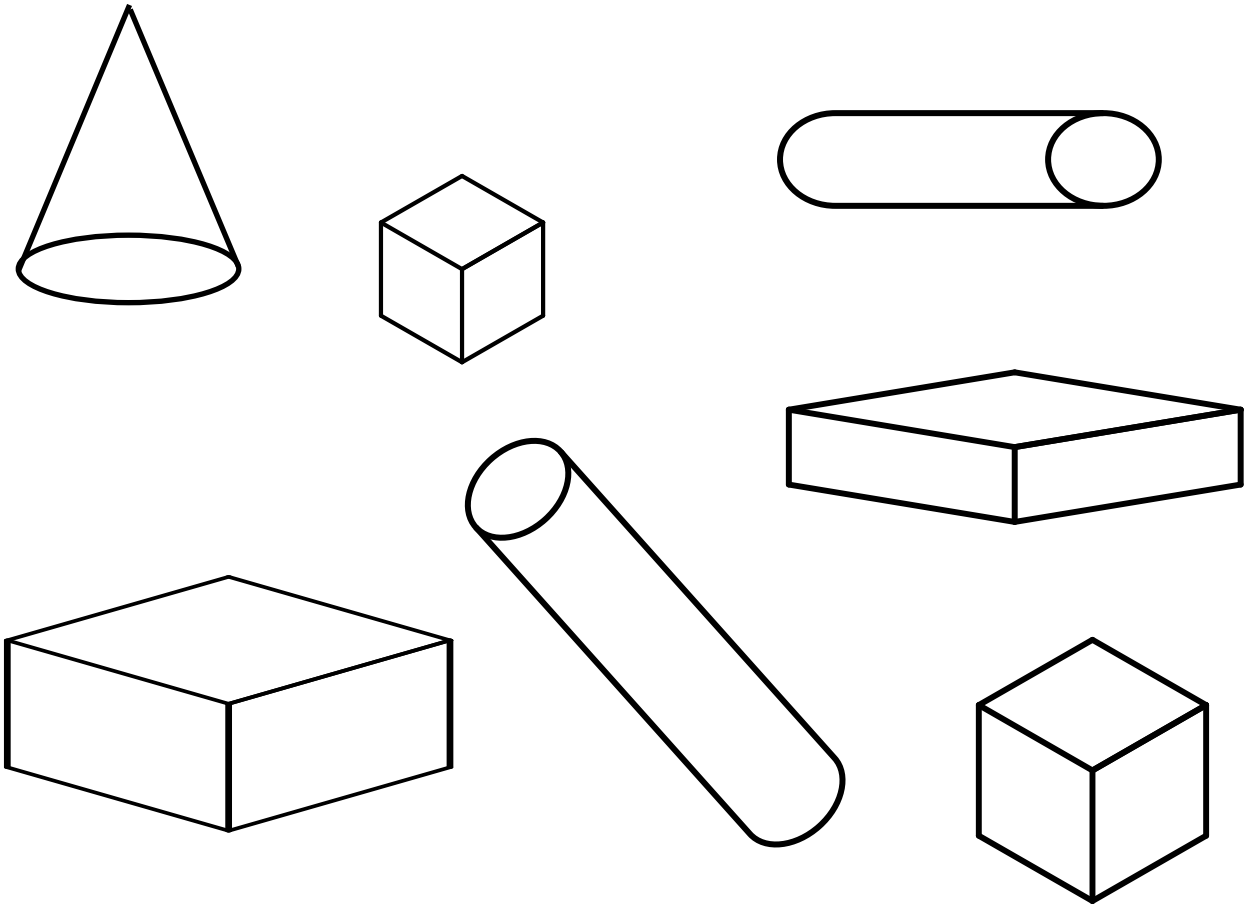